MA	Flächen Einf		OSZ IMT	
Name:	Datum:	Klasse:	Blatt Nr.: 1 / 1	Lfd. Nr.:

Fläche	Name der Fläche	Flächeninhalt
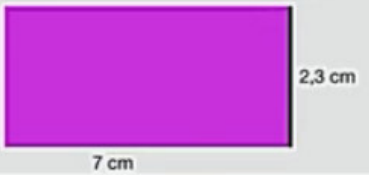		
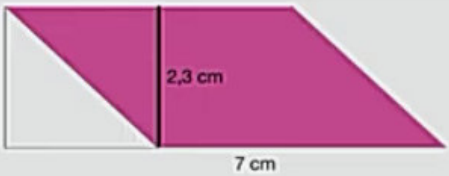		
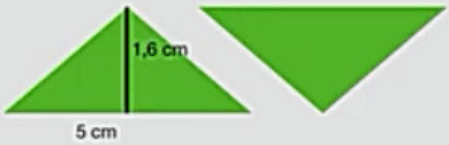		
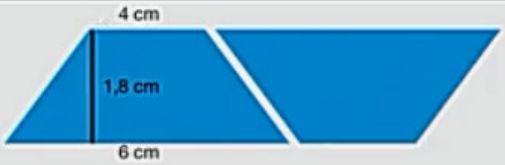		

2020 A. Wendt

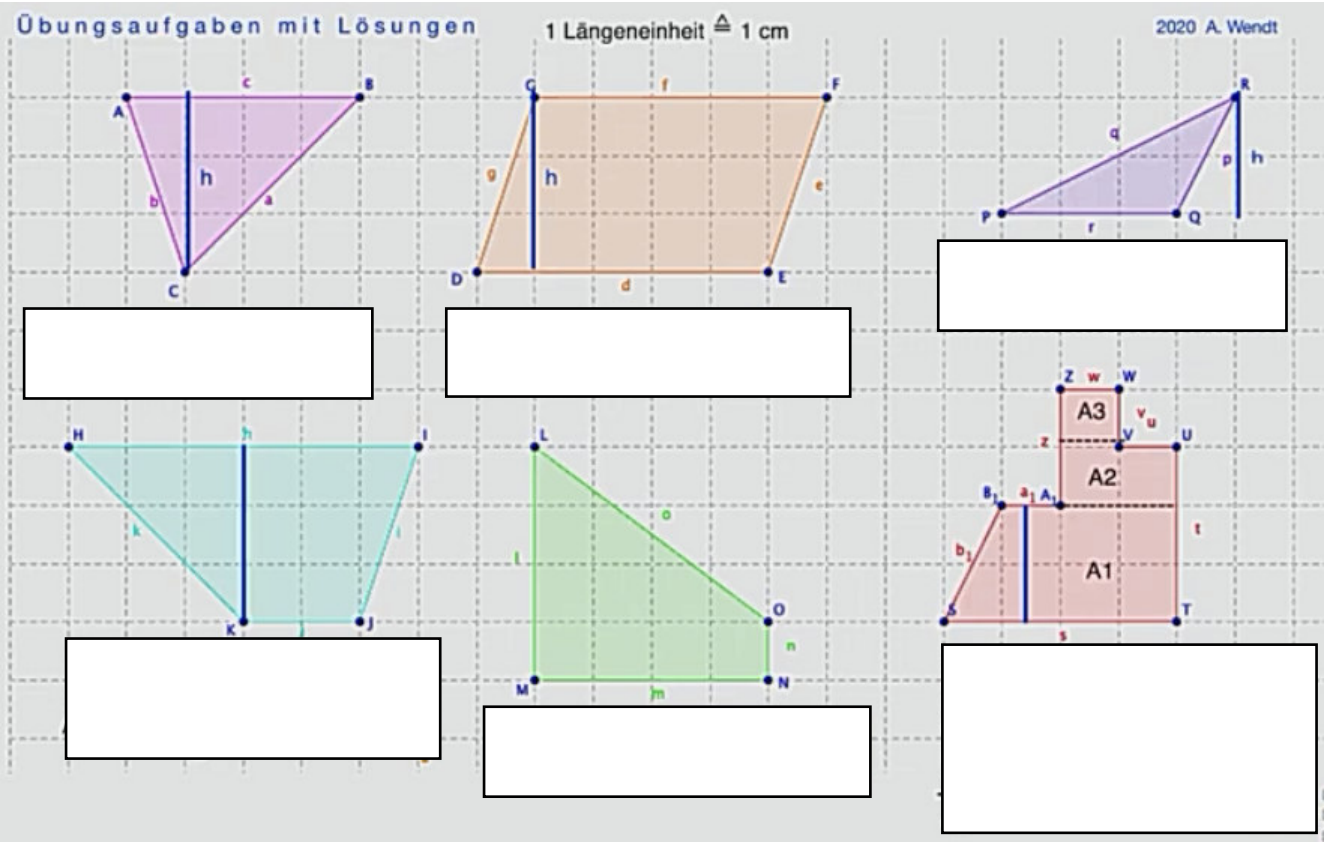